Algebra Puzzle Grids

Find the value of the pictures and the missing totals in each grid.

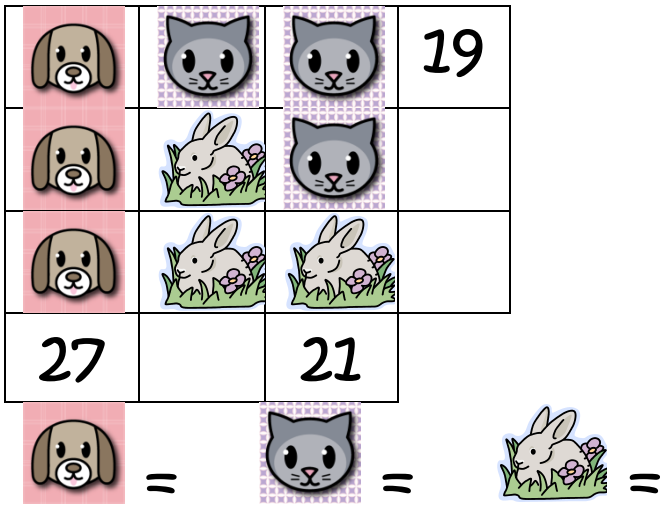

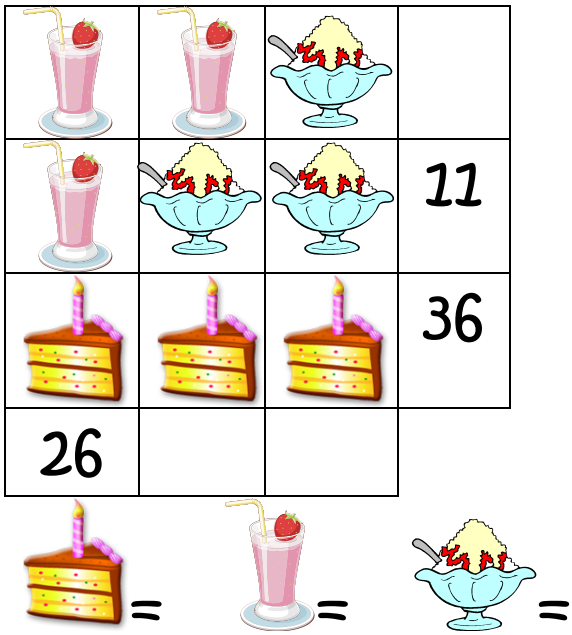

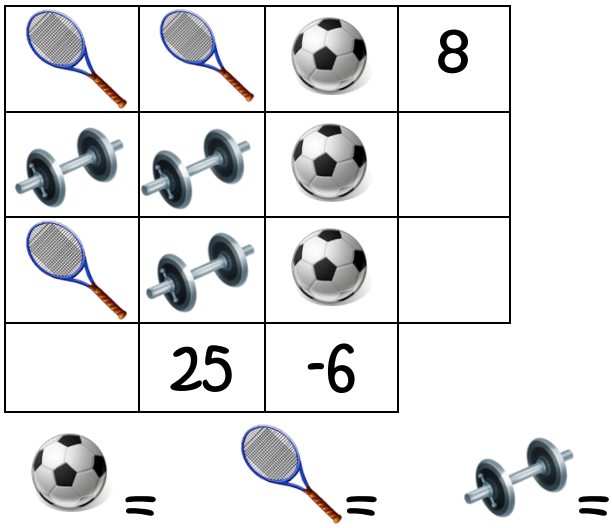

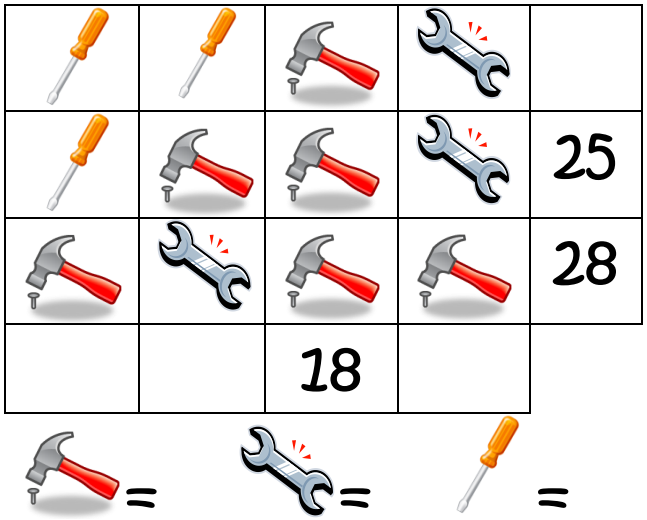

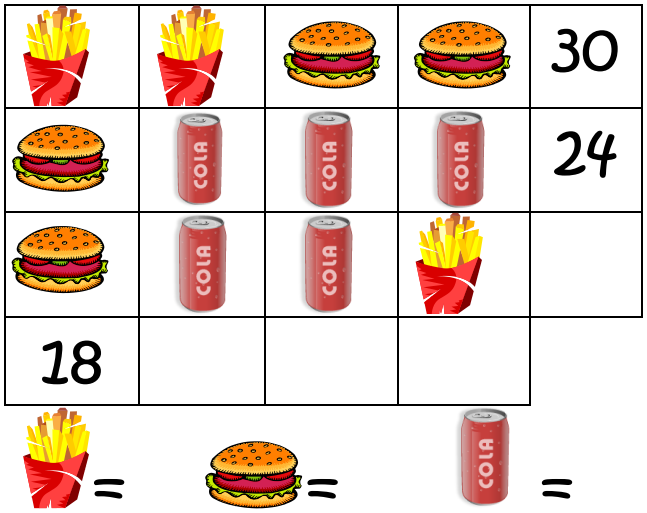

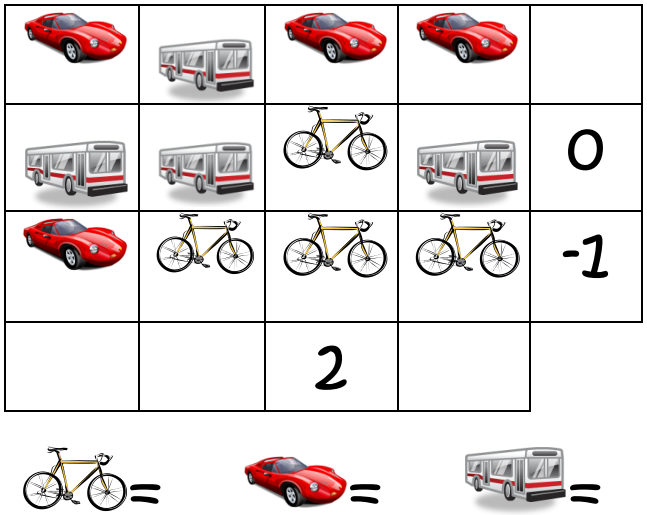