OLI: To find 1 more and 1 less to 10.

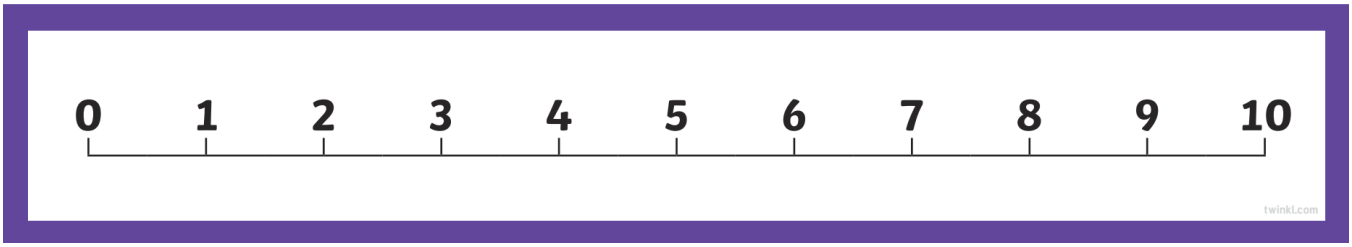

Can you find 1 less and 1 more than the number shown?

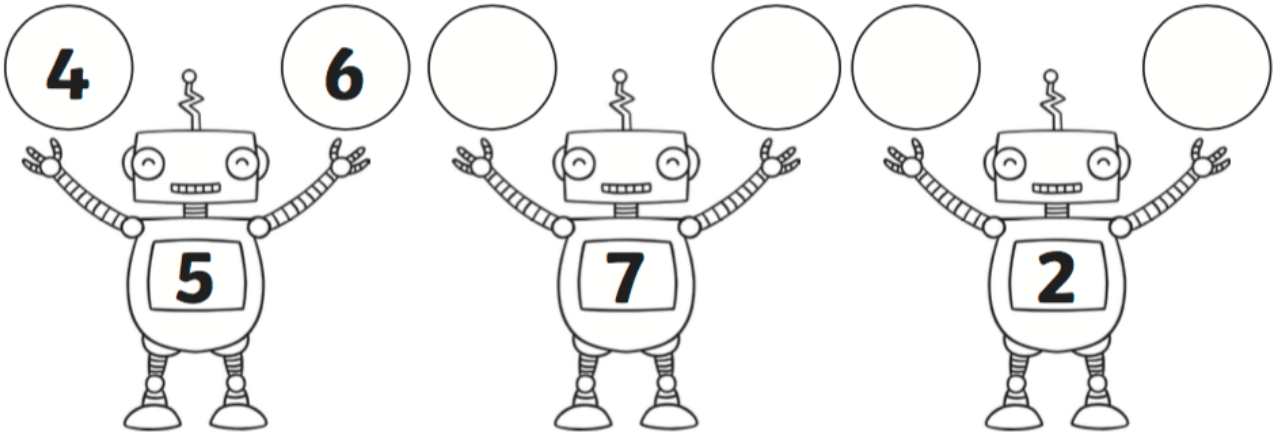

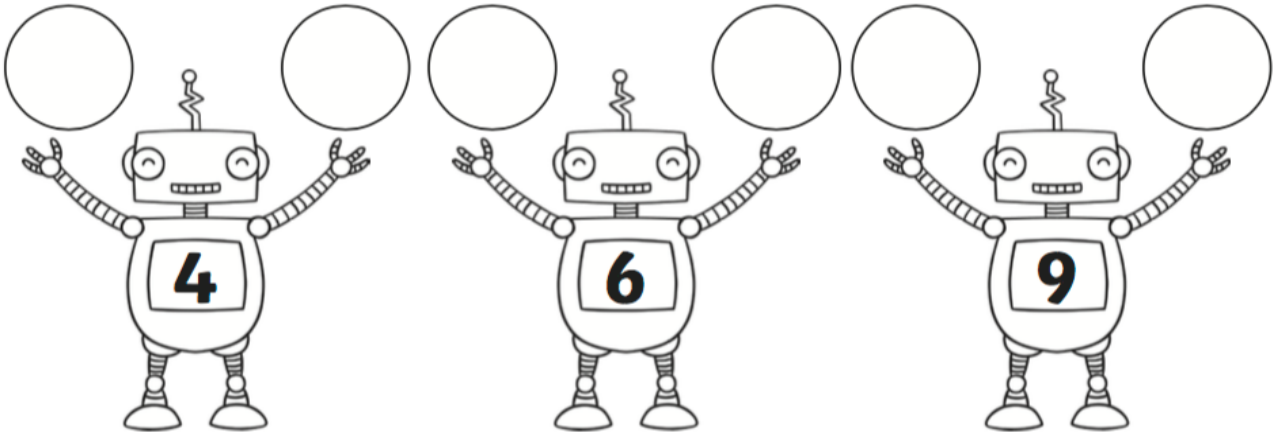

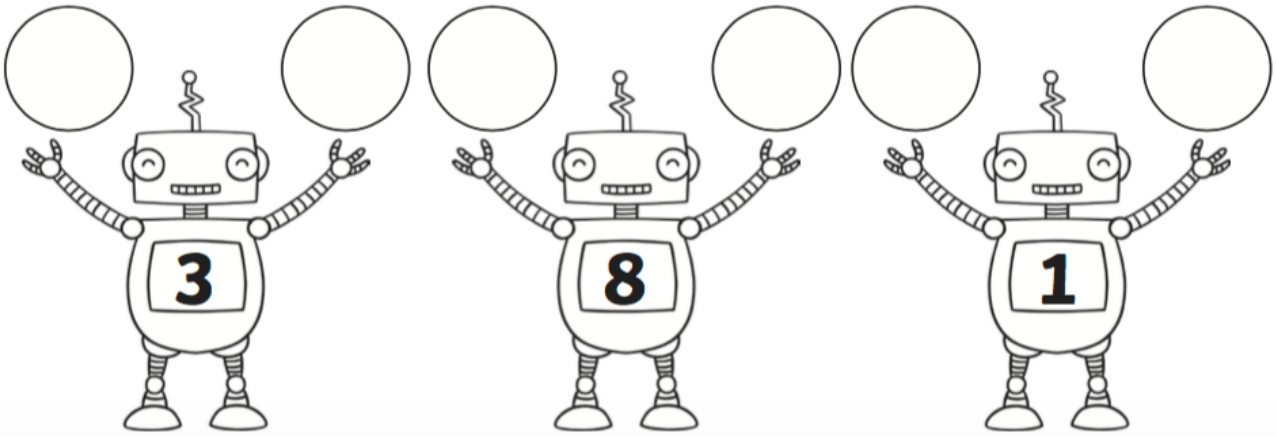

OLI: To find 1 more and 1 less to 20.

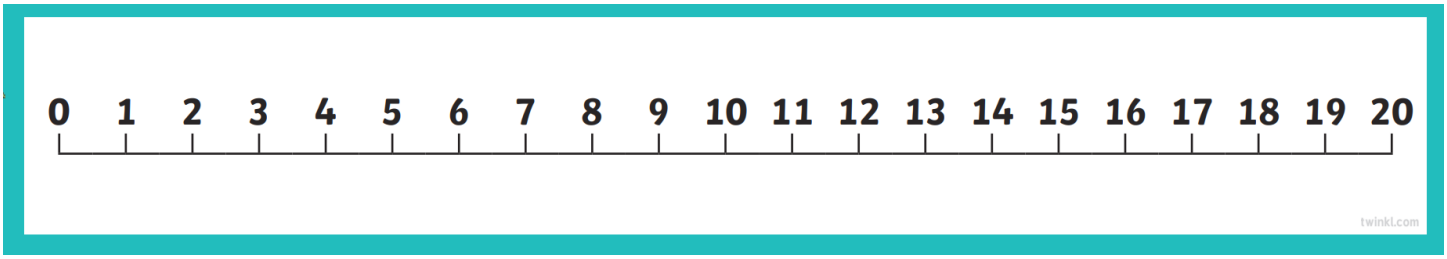

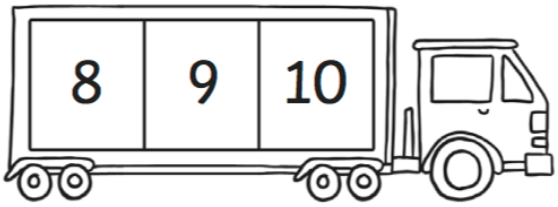

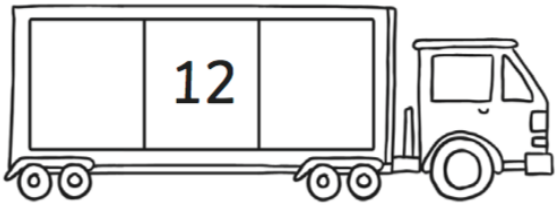

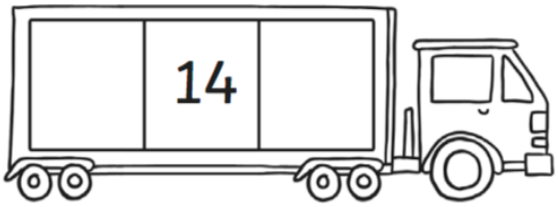

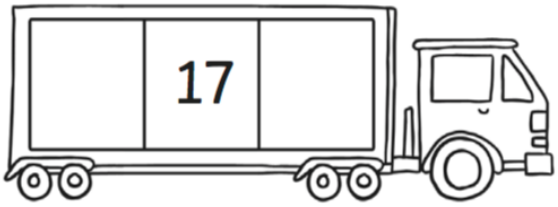

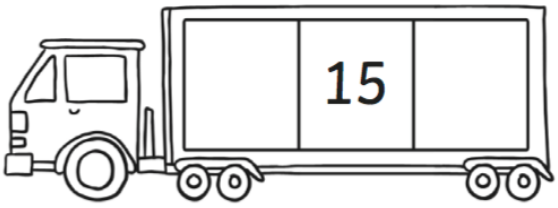

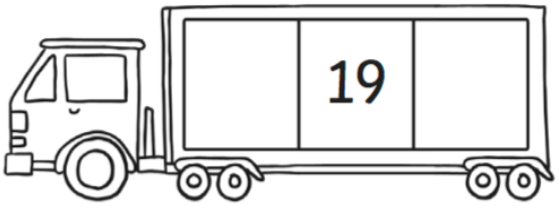

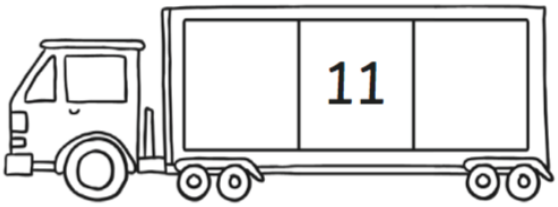

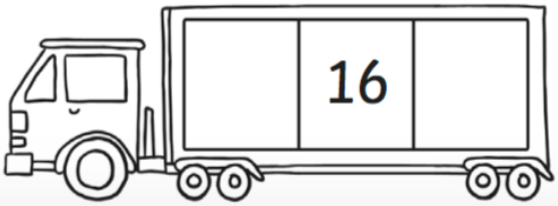

OLI: To find 1 more and 1 less.

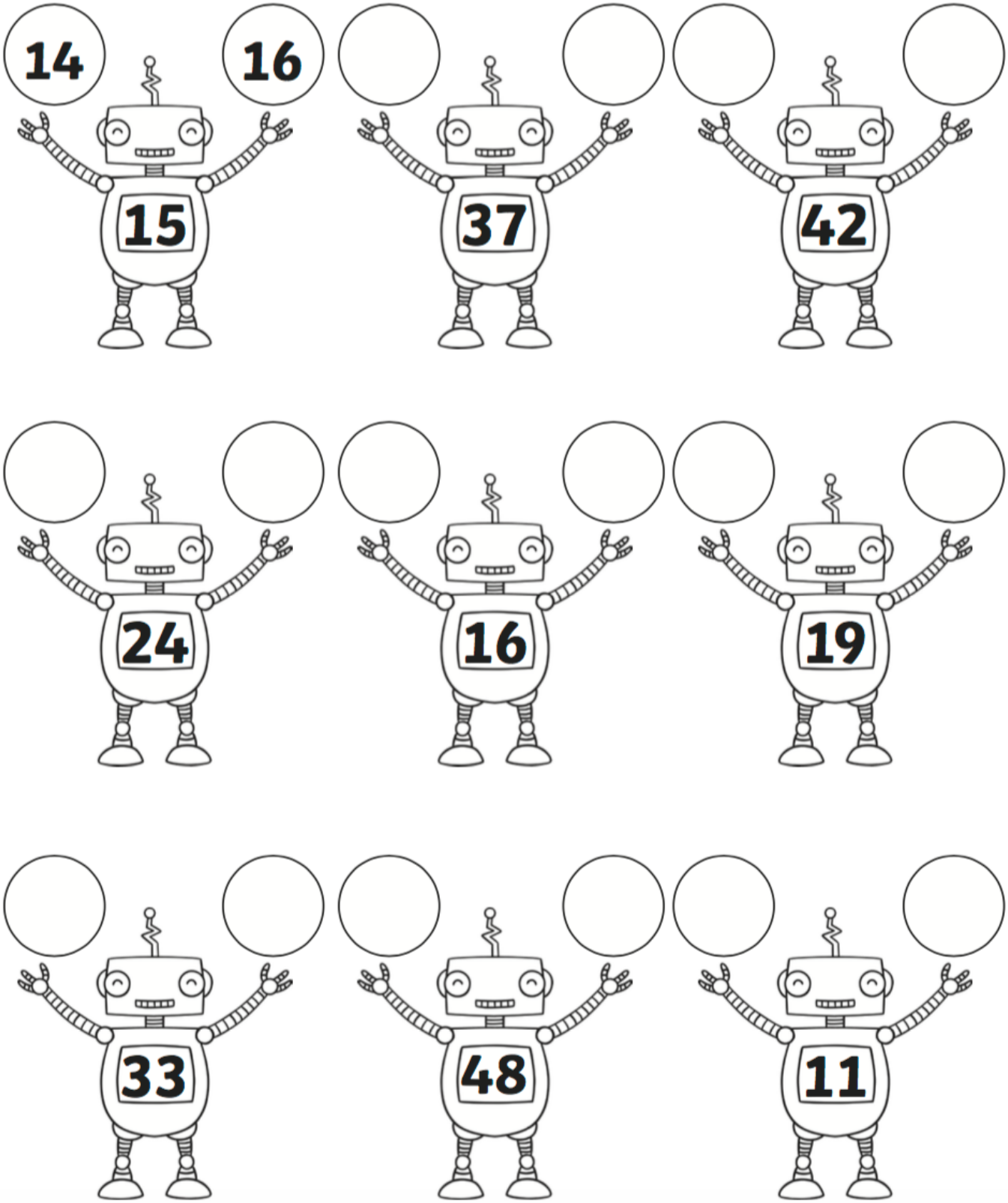

Can you find 1 more and 1 less than the number shown?