1 Show how many cherries each child has.

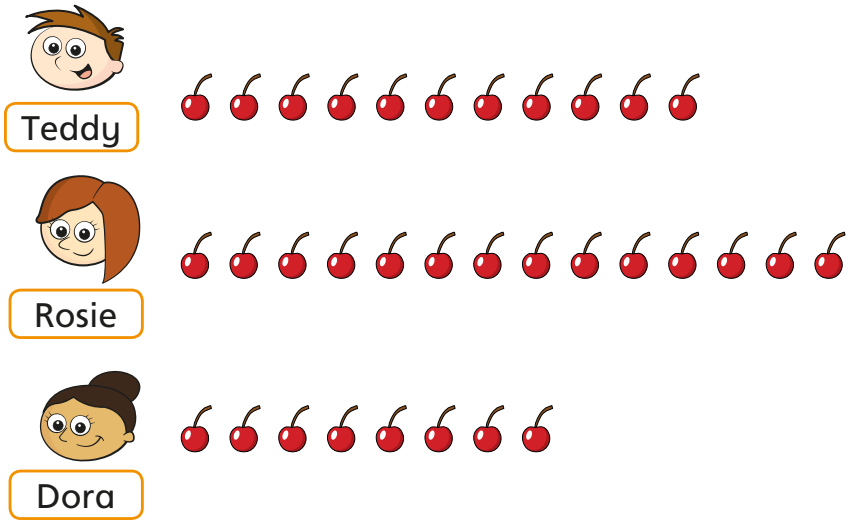

a) Who has the most cherries?

b) Who has the least cherries?

c) Whitney has more cherries than Dora, but fewer cherries than Teddy.

Draw Whitney's cherries.

2 **a)** Draw counters to show each number.

13		
17		
14		

b) Write the numbers in order.
Start with the smallest number.

c) Write the numbers in order.
Start with the greatest number.
What do you notice?

© White Rose Maths 2019